Name: .....

GreatMathWorksheets

Level 2
Unit 3.1

Counting Dots with Numbers 1 to 6

Complete 2 pages (page 21 & 22) within 3 minutes with > 95% accuracy.

Time Taken: ..... Total Score: .....

Count the numbers from 1 to 10.

1	2	3	4	5
6	7	8	9	10

1.

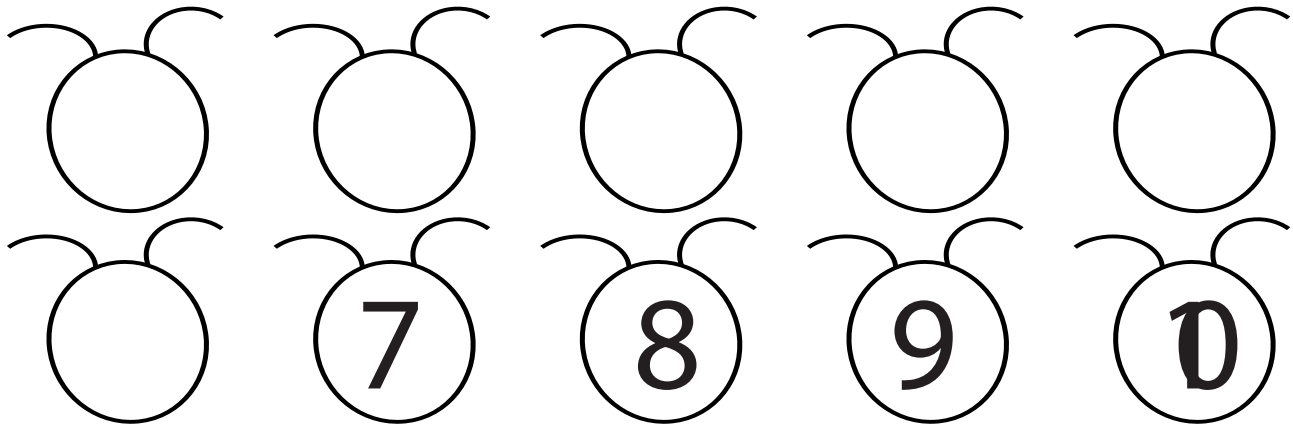

Write the numbers from 1 to 6.

2.

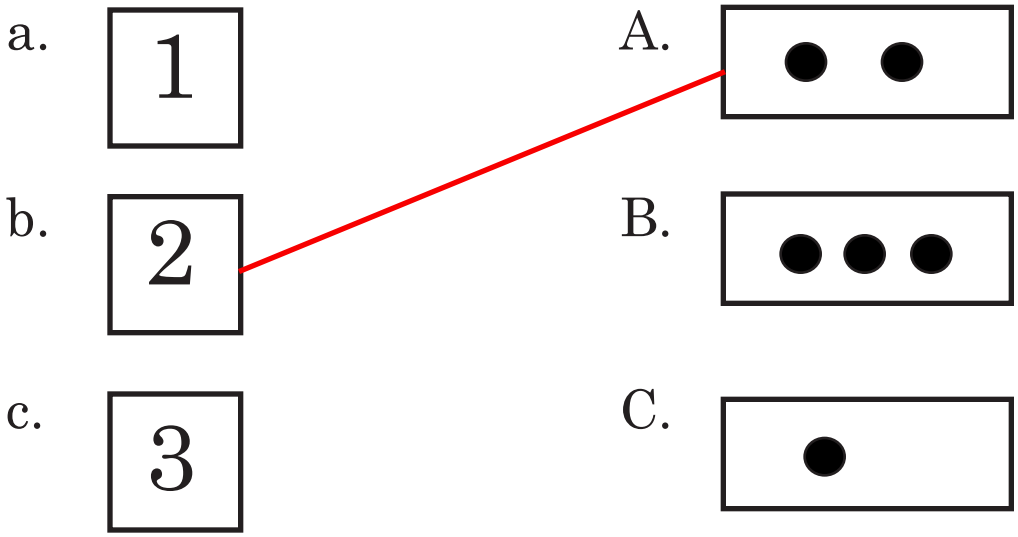

Match the following.

© Great Math Worksheets. Unauthorized copying or reproduction of this worksheet is strictly prohibited.

Counting Dots with Numbers 1 to 6

3. Count the dots and write the numbers.

a.

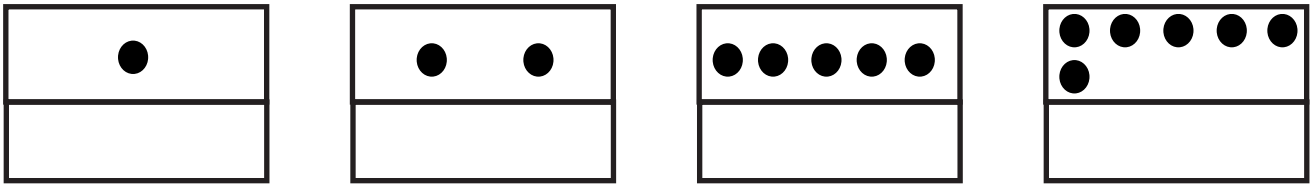

b.

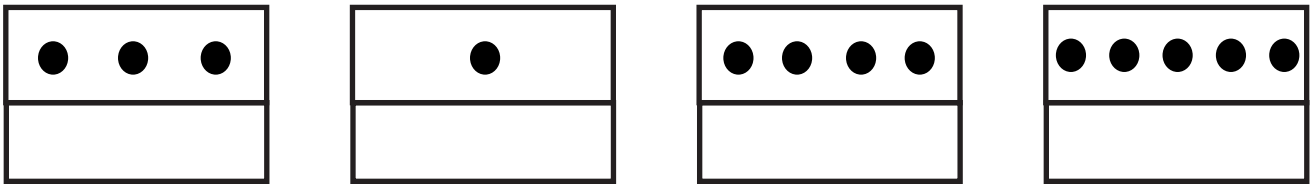

c.

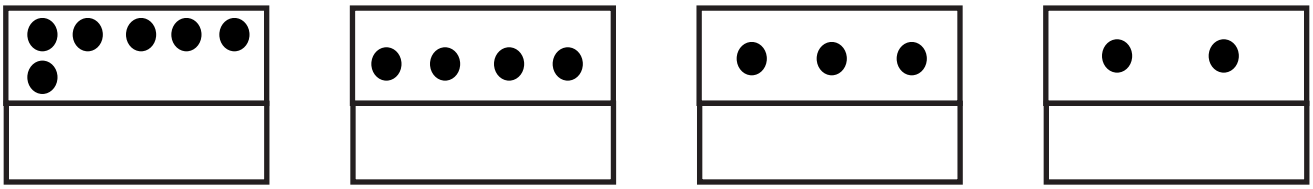

4. Solve the following problems.

Extra

i.

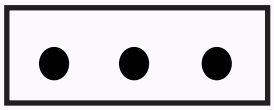

The dots show the age of Martin.

So, Martin is ☐ years old.

ii.

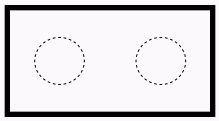

Draw dots to show the number of hands you have.

I have ☐ hands.

© Great Math Worksheets. Unauthorized copying or reproduction of this worksheet is strictly prohibited.