Name: .....

GreatMathWorksheets

Level 2
Unit 4.1

Counting Dots with Numbers 1 to 5

Complete 2 pages (page 31 & 32) within 4 minutes with > 95% accuracy.

Time Taken: ..... Total Score: .....

1. Count the dots and write the numbers.

a. 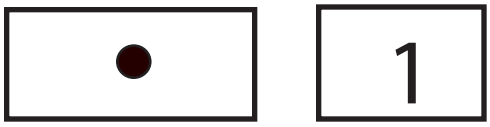

b. 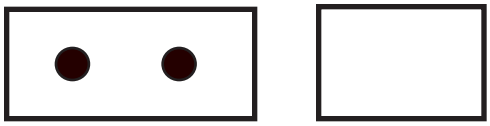

c. 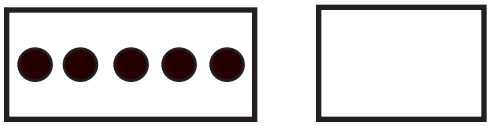

d. 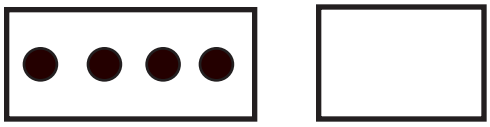

e. 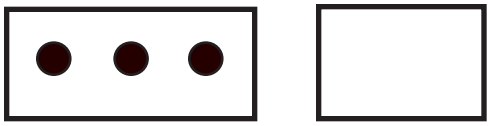

f. 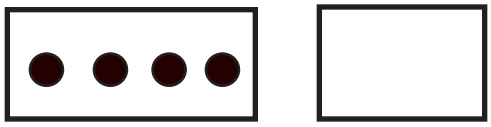

g. 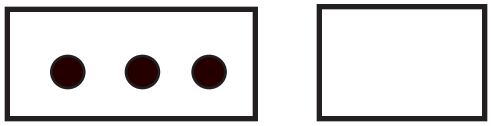

h. 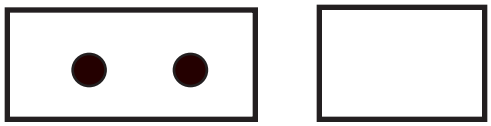

i. 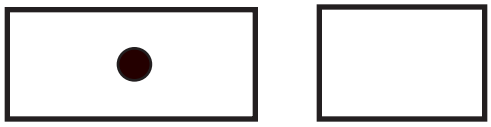

j. 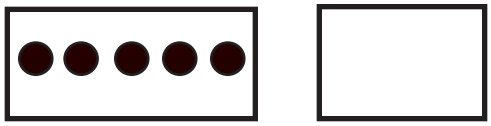

2. Write the numbers for the dots in each box.

a. 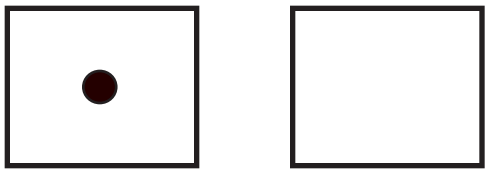

b. 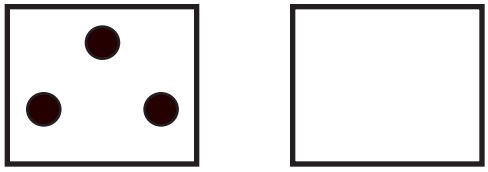

c. 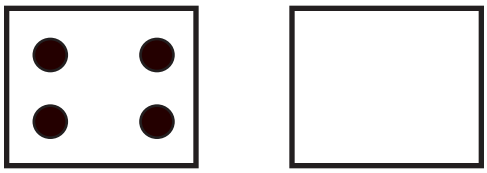

d. 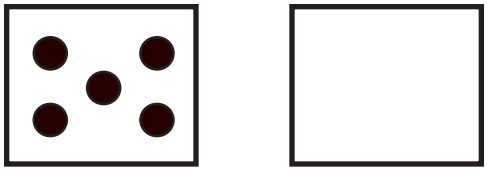

© Great Math Worksheets. Unauthorized copying or reproduction of this worksheet is strictly prohibited.

Counting Dots with Numbers 1 to 5

3. Write the numbers for the dots in each box.

a. 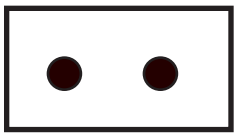

b. 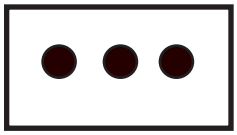

c. 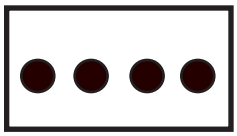

d. 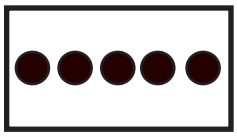

e. 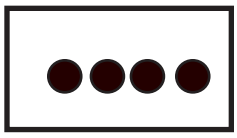

f. 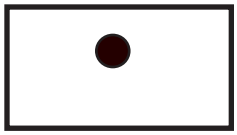

g. 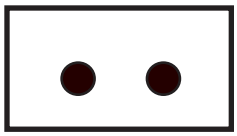

h. 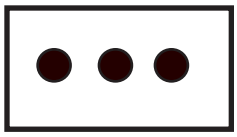

4. Solve the following problems.

Extra

i.

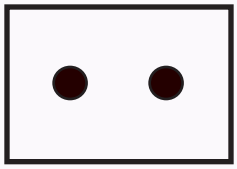

The dots show the number of tennis players of a match.

So, there are ☐ players.

ii.

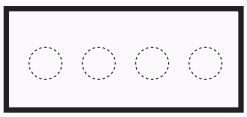

Draw a dot to show each of the number letters in the word 'TIME'.

T I M E

So, there are ☐ letters in the word 'TIME'.

© Great Math Worksheets. Unauthorized copying or reproduction of this worksheet is strictly prohibited.